"כַּמָּה אֳנִיּוֹת?"

הַקִּיפוּ אֶת הַמִּסְפָּר הַמַּתְאִים לְפִי כַּמּוּת הָאֳנִיּוֹת שֶׁבָּיָם

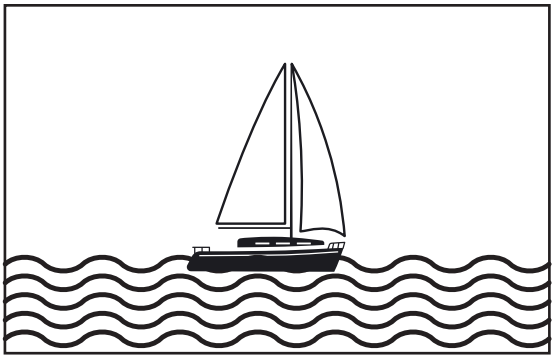

2 0 1

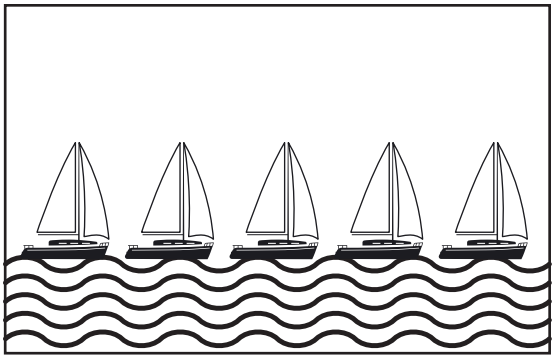

1 3 5

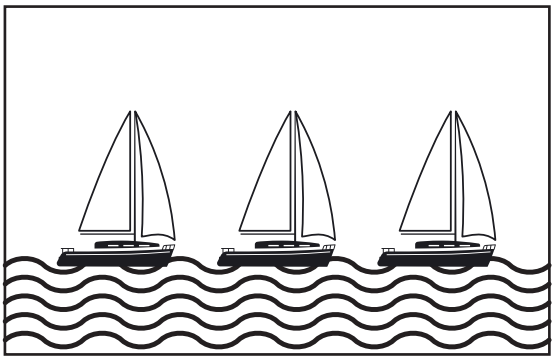

5 3 4

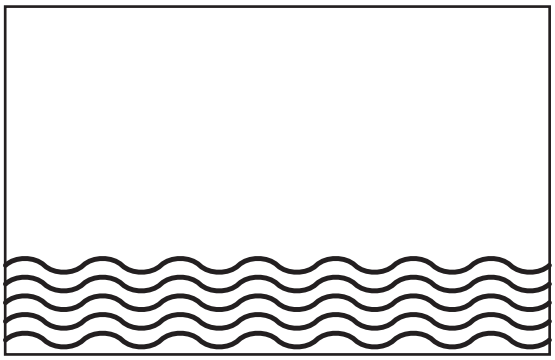

0 4 1

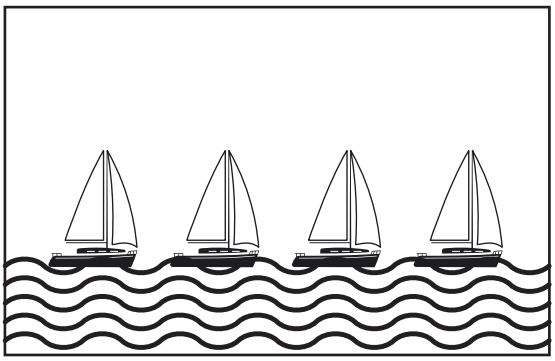

1 4 2

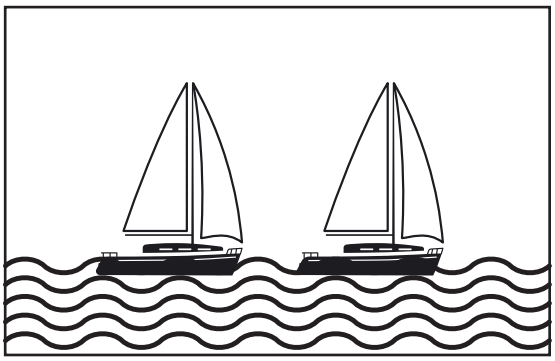

4 2 5

© כל הזכויות שמורות ל מובילים בעשיה. לחומרים נוספים: movilim1234@gmail.com